# Thank you for your interest!

Thank you for visiting my account and for your recent purchase. I hope these end-of-year review worksheets for grade 2 met your expectations and needs.

You will receive three **spiral review worksheets in this file for grade 2.**

These math activities are great for reviewing grade 2 math.

These worksheets were taken from my [2nd-grade math spiral review activity pack](#).

If you loved these worksheets, you could check out the entire pack of 20 spiral activities here.

**Psst: Are you a homeschooling parent? If you are, make sure to download this 40+ page homeschooling planner.**

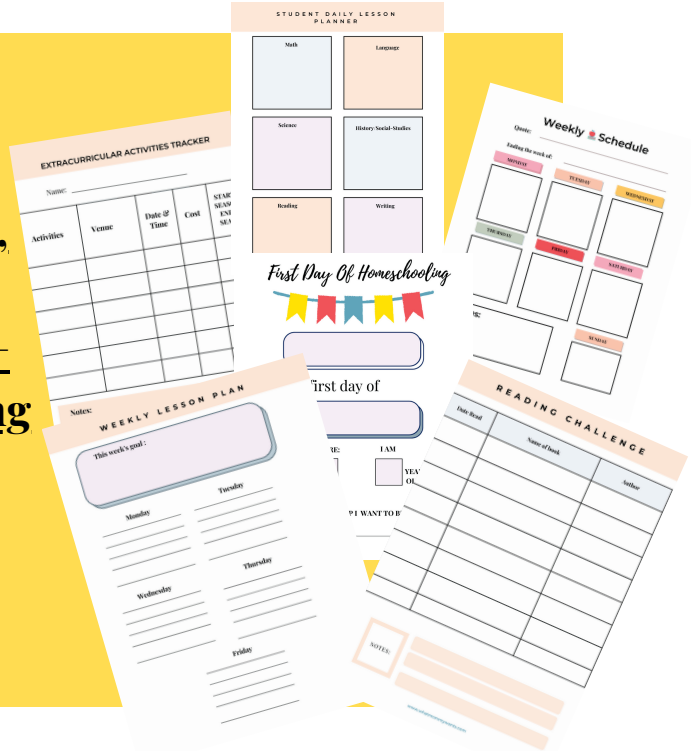


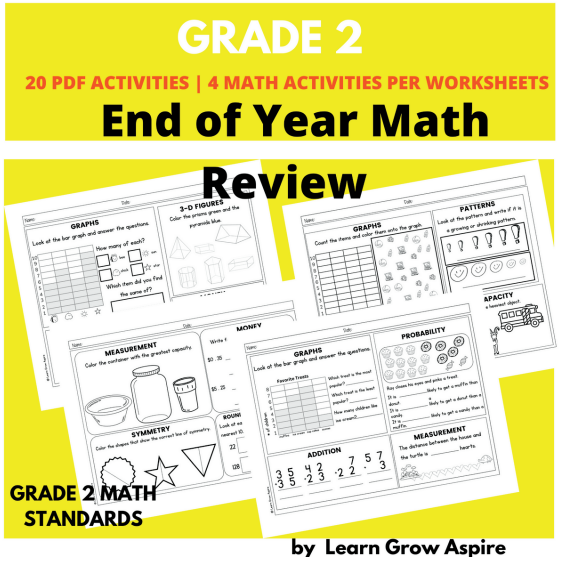


**Thank you,**
**Anna from Learn Grow Aspire**

Name: Date:

## SKIP COUNT BY 20'S

Count by 20 from 20 to 300

20 ☐ ☐ ☐ 100

☐ ☐ ☐ 180 ☐

☐ ☐ ☐ ☐ ☐

## BUILDING 3-DIGIT NUMBERS

EXAMPLE: 345 = 300 + 40 + 5

☐ = 500 + 30 + 9

☐ = 300 + 10 + 8

☐ = 200 + 60 + 6

## 2 SINGLE DIGITS ADDITION

Mental Math

3 + 3 = ☐ 5 + 4 = ☐

7 + 4 = ☐ 6 + 7 = ☐

## MISSING NUMBER

Write the number that must be added to make the number sentence true.

☐ + 7 = 12

3 + ☐ = 15

@ Learn Grow Aspire

Name: Date:

## SORTING

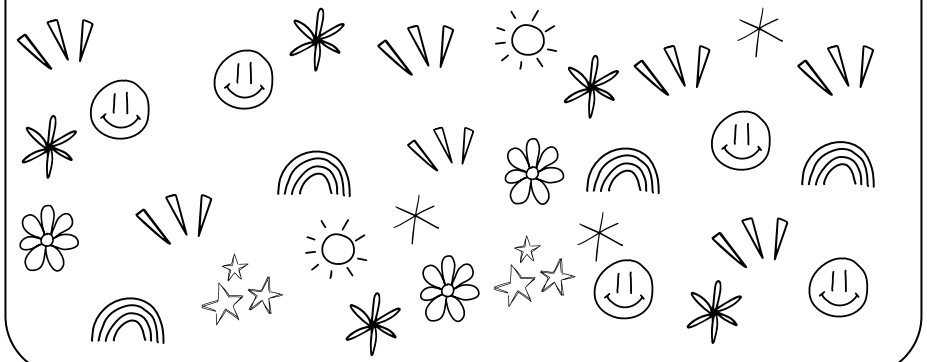

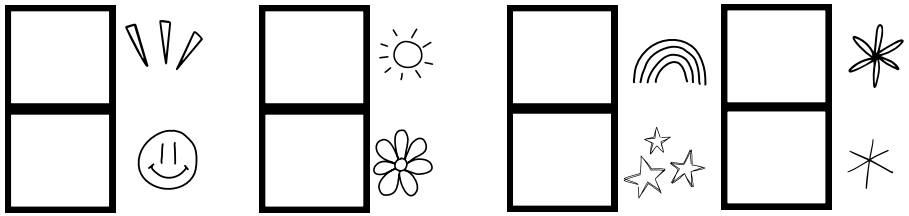

Find and count the following characters.

## PATTERNS

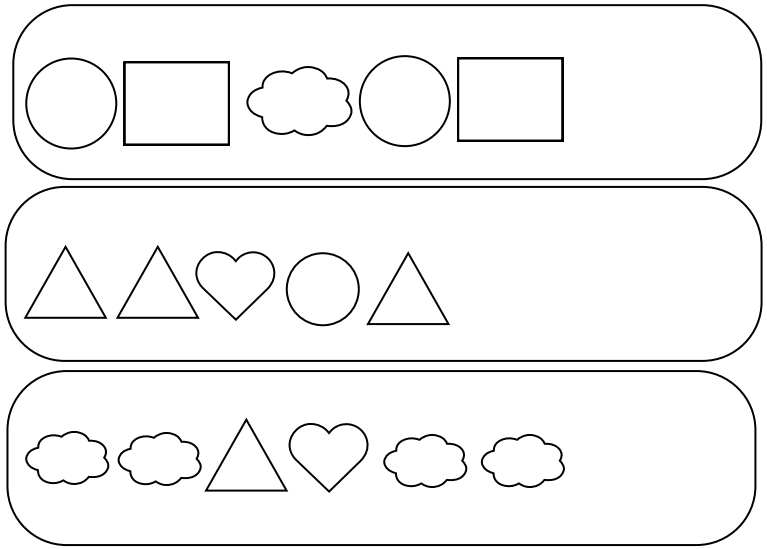

Draw the next object to complete each pattern.

## MULTIPLICATION

8 x 4 = ☐ 3 x 7 = ☐

6 x 3 = ☐ 4 x 2 = ☐

## SYMMETRY

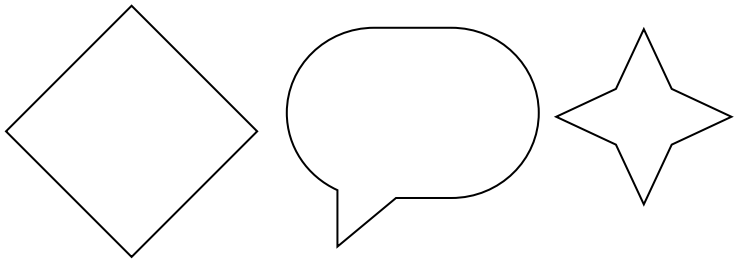

Color the symmetrical objects.

@ Learn Grow Aspire

Name: Date:

# GRAPHS

Look at the bar graph and answer the questions.

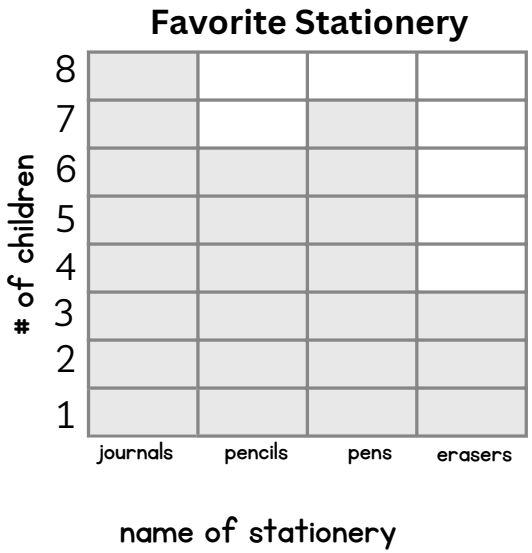


Which stationery is the most popular?

_____

How many kids like journals?

_____

How many children like pencil? _____

What is the title of the graph? _____

# PROBABILITY

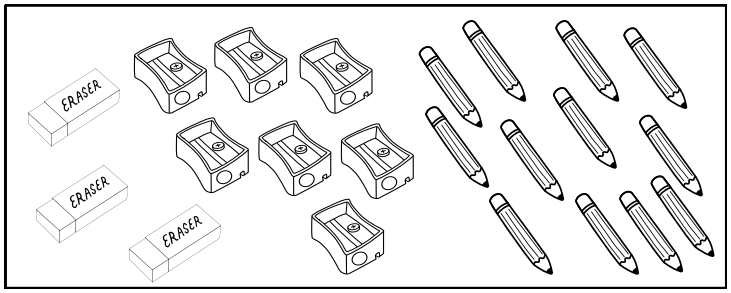


Tracy closes her eyes and picks a stationery.

It is _____likely to get a pencil than an eraser.

It is _____ likely to get an eraser than a sharpener.

It is _____ likely to get a pencil than a sharpener.

# SUBTRACTION

| | | | |
|---|---|---|---|
| 95 | 39 | 7 | 66 |
| -20 | -27 | -3 | -6 |
| _____ | _____ | _____ | _____ |
| _____ | _____ | _____ | _____ |

# MEASUREMENT

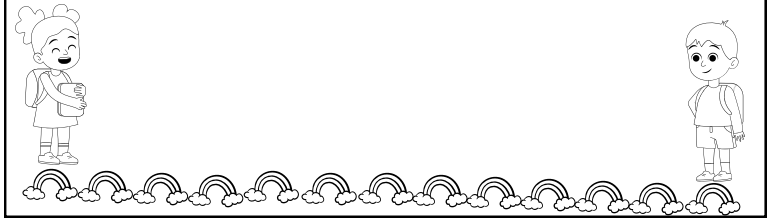

The distance between the kids is _____ rainbows.

@ Learn Grow Aspire