THANK YOU!

Thank you for visiting my account and for your recent download.

I hope this preschool math addition resource meets your expectations and needs. It saves you time and is super helpful for your child at home or kids in the classroom.

If you have any questions or suggestions or notice an error, please email me at anna@learngrowaspire.com so I can make it right.

Thank you so much for your support.

Anna

Terms of use

This product is for personal and non-commercial use.

If you have questions regarding the terms of use please get in touch with me at anna@learngrowaspire.com

Clip arts from: Rainbow Sprinkle

Stay Connected For Exclusive Printables!

Subscribe to my email list to be notified when I add new resources and receive FREE exclusive printables and more!

Name: _____

ADDITION

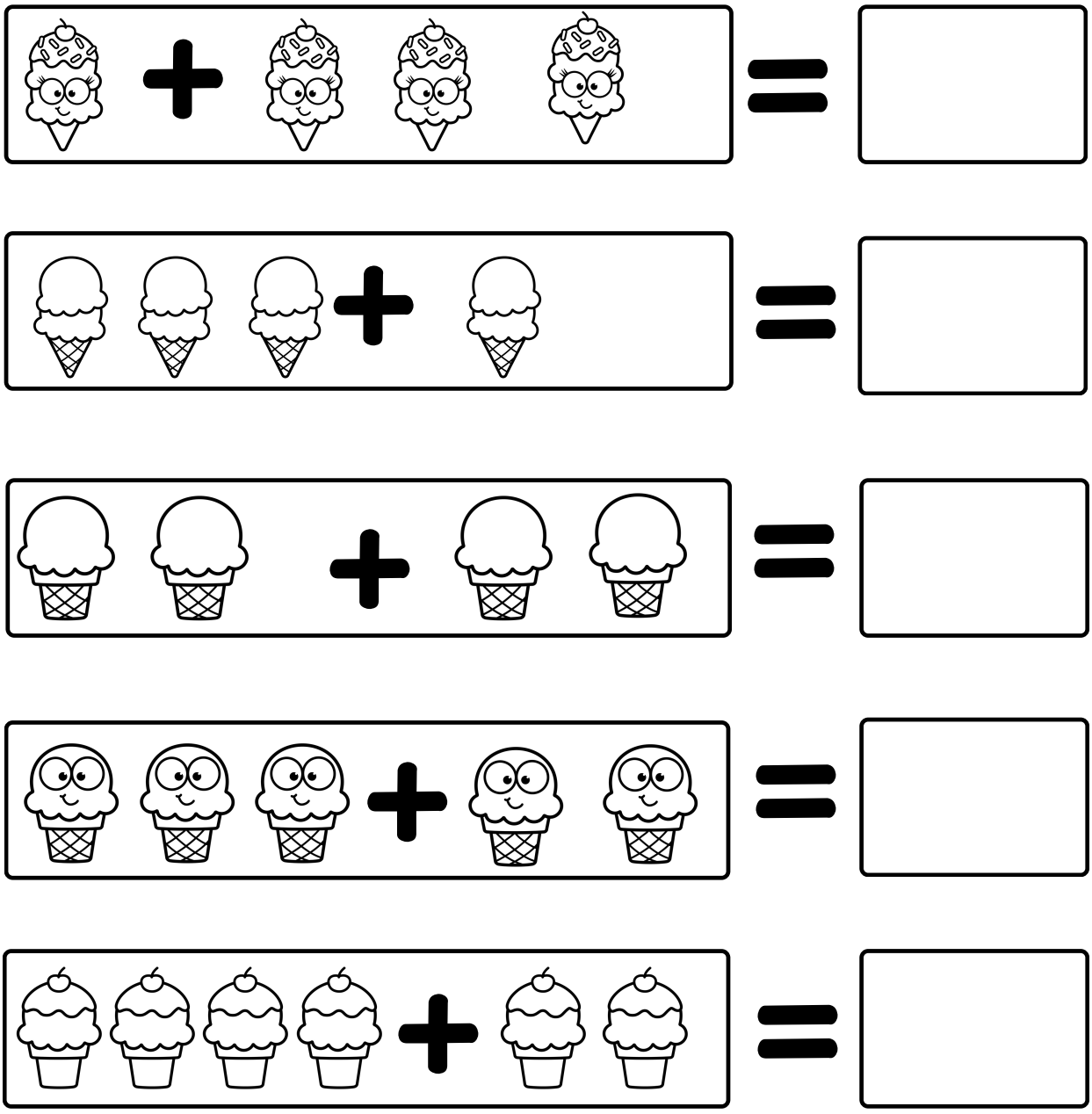

Directions: Let's count the ice creams together to find the total.

© Learn Grow Aspire By Anna K

Name: _____

ADDITION

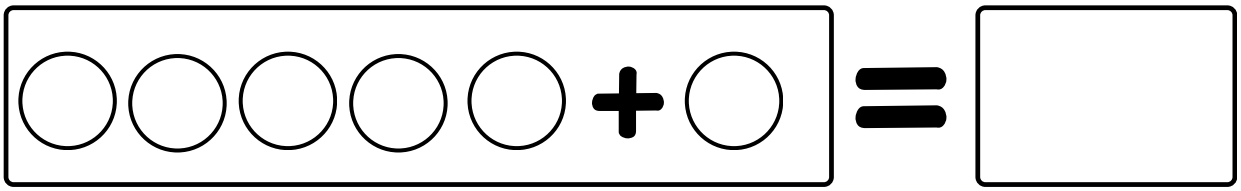

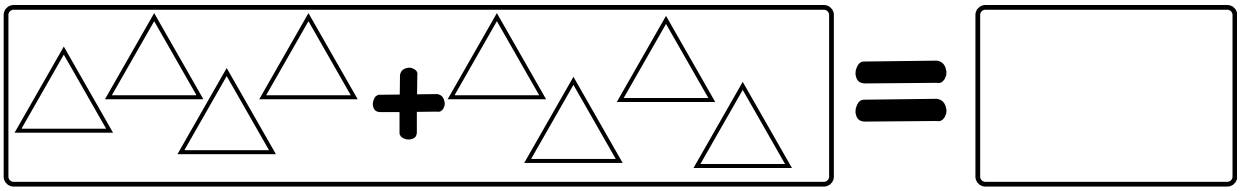

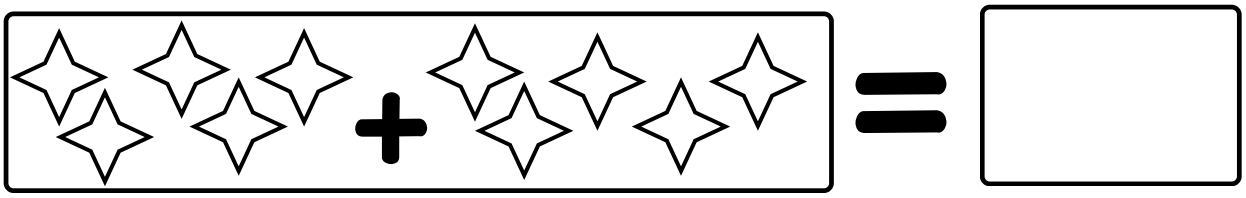

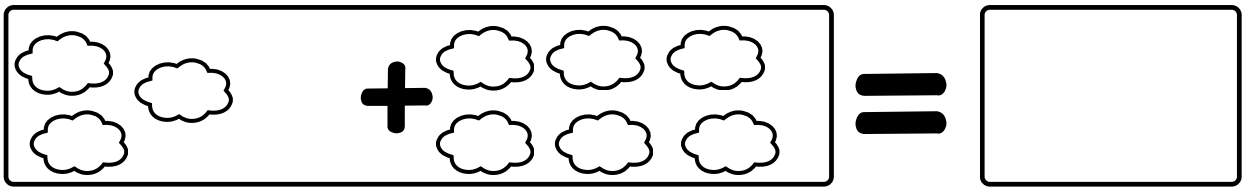

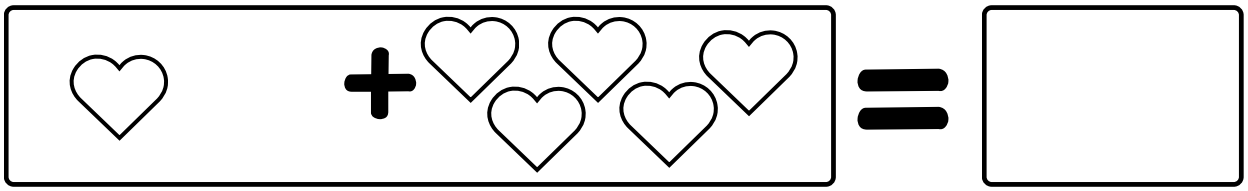

Directions: Let's count the shapes together to find the total.

© Learn Grow Aspire By Anna K

Name: _____

HOT COCOA ADDITION

Directions: Fill in the missing number. Color the hot cocoa.

0 — 1 — 2 — 3 — 4 — 5 — 6 — 7 — 8 — 9 — 10

5 + 1 =

2 + 2 =

3 + 3 =

0 + 3 =

4 + 2 =

© Learn Grow Aspire By Anna K

Name: _____

HOT COCOA ADDITION

Directions: Fill in the missing number. Color the hot cocoa.

0 — 1 — 2 — 3 — 4 — 5 — 6 — 7 — 8 — 9 — 10

7 + 1 =

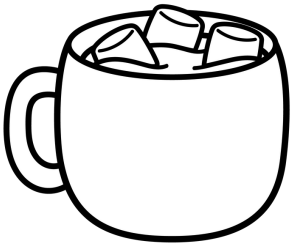

4 + 1 =

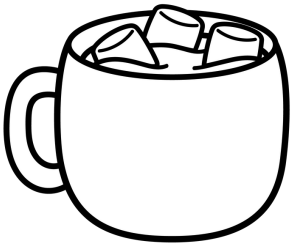

3 + 2 =

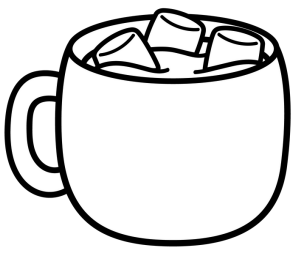

9 + 0 =

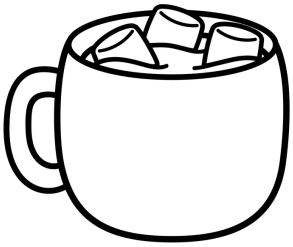

6 + 2 =

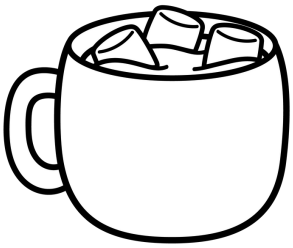

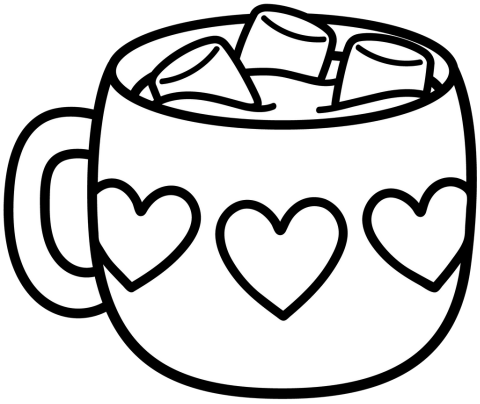

© Learn Grow Aspire By Anna K

Name: _____

TEDDY BEAR ADDITION

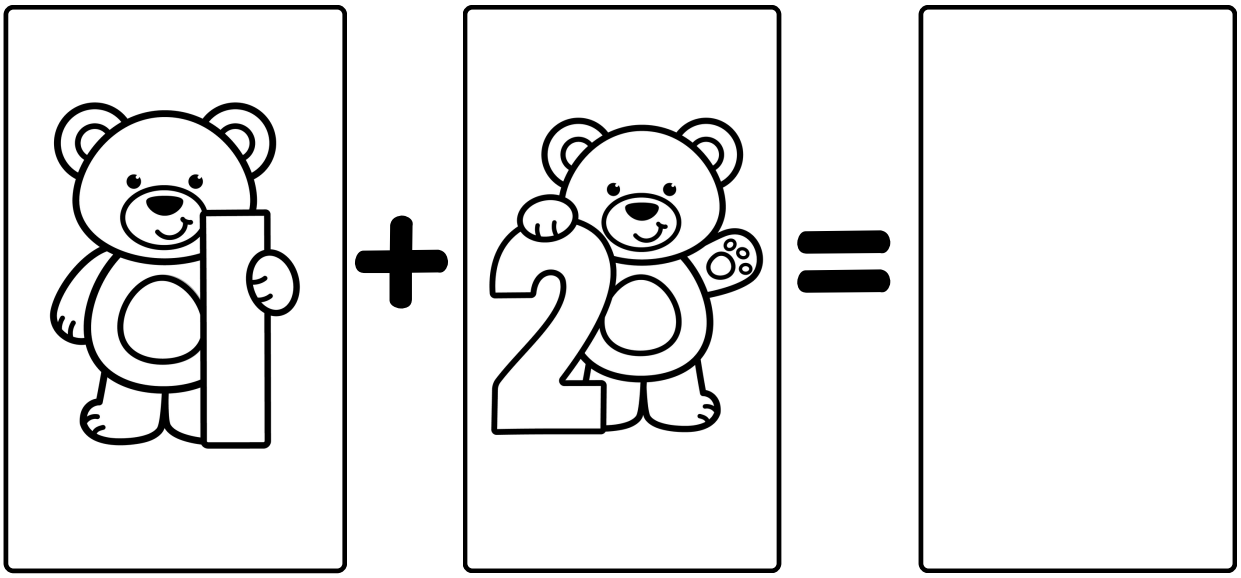

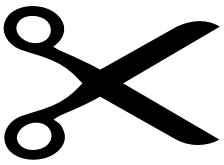

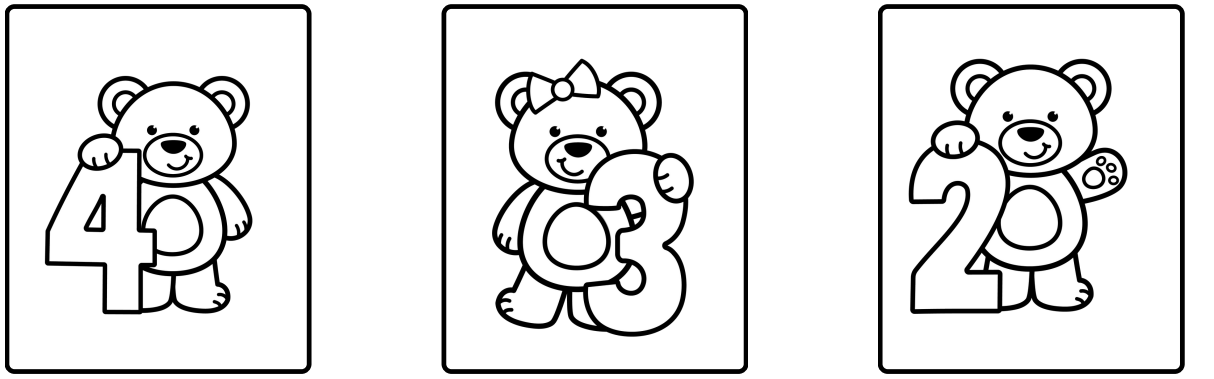

Directions: Count the numbers the bears are holding together to find the total.
Cut and paste the bear who is holding the total.

© Learn Grow Aspire By Anna K

Name: _____

TEDDY BEAR ADDITION

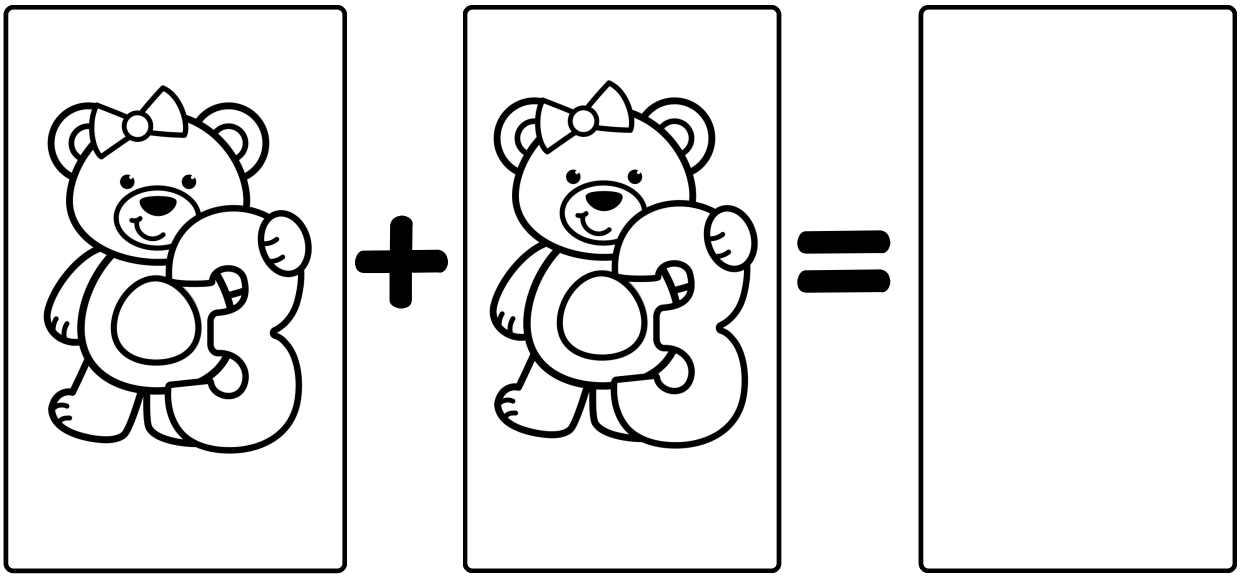

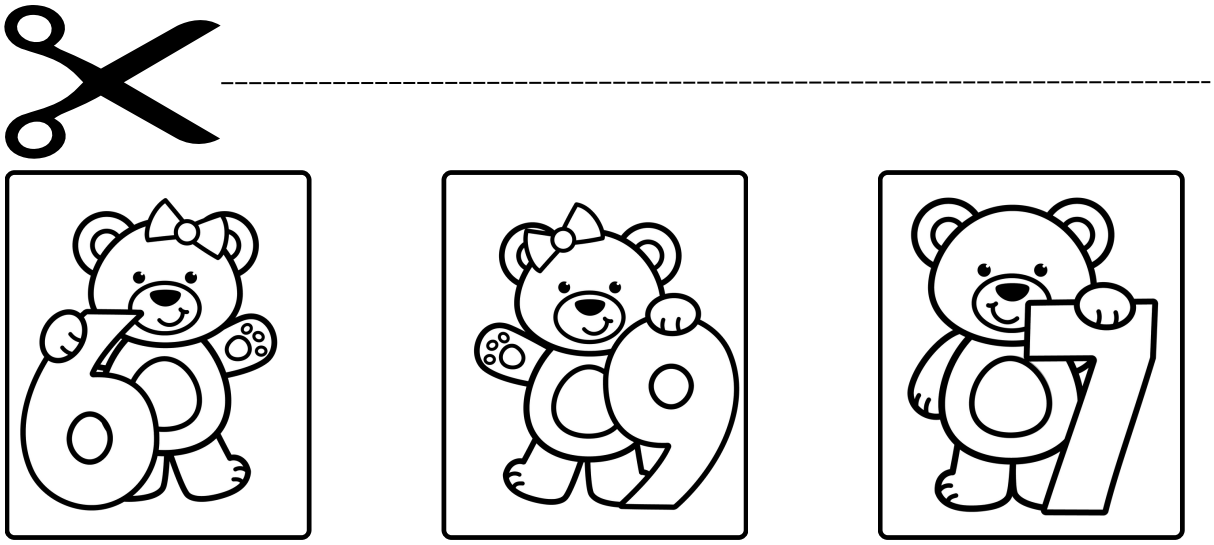

Directions: Count the numbers the bears are holding together to find the total.
Cut and paste the bear who is holding the total.

© Learn Grow Aspire By Anna K

Name: _____

TEDDY BEAR ADDITION

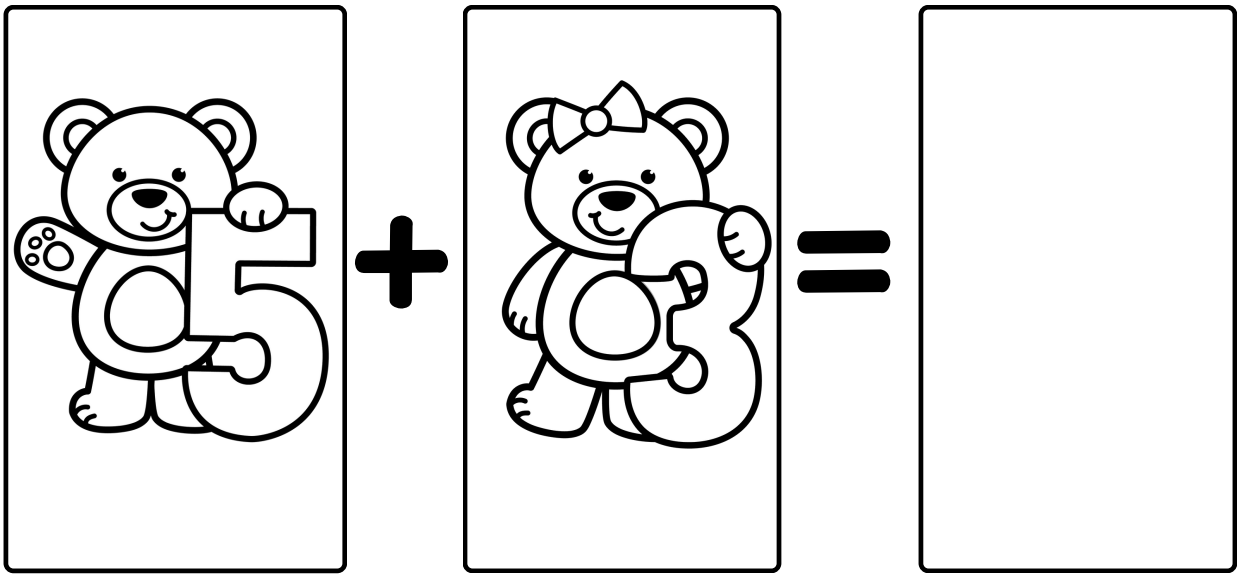

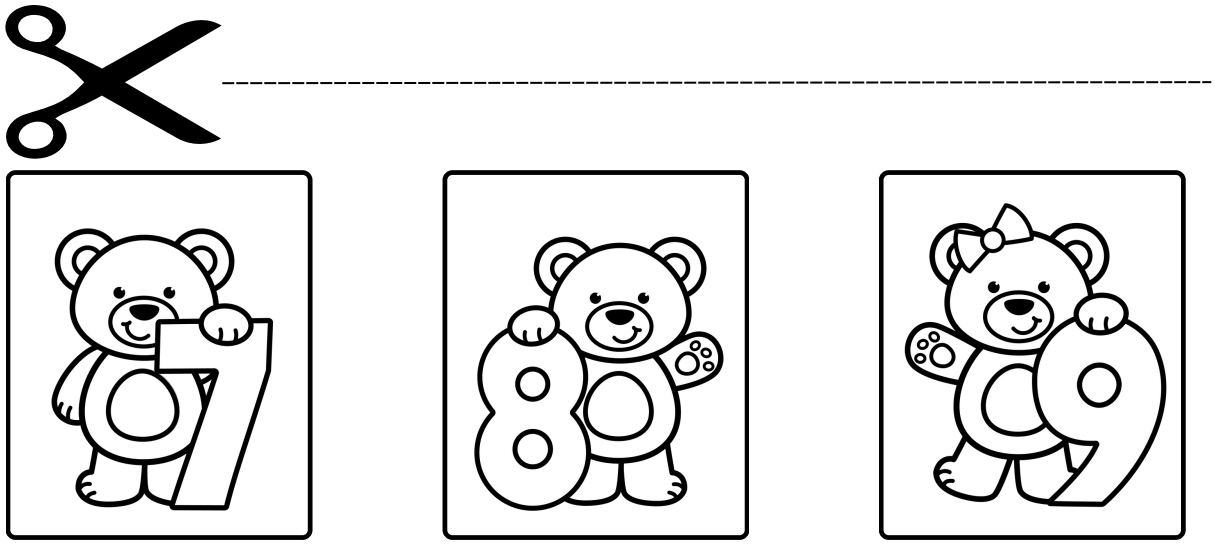

Directions: Count the numbers the bears are holding together to find the total.
Cut and paste the bear who is holding the total.

© Learn Grow Aspire By Anna K

Name: _____

TEDDY BEAR ADDITION

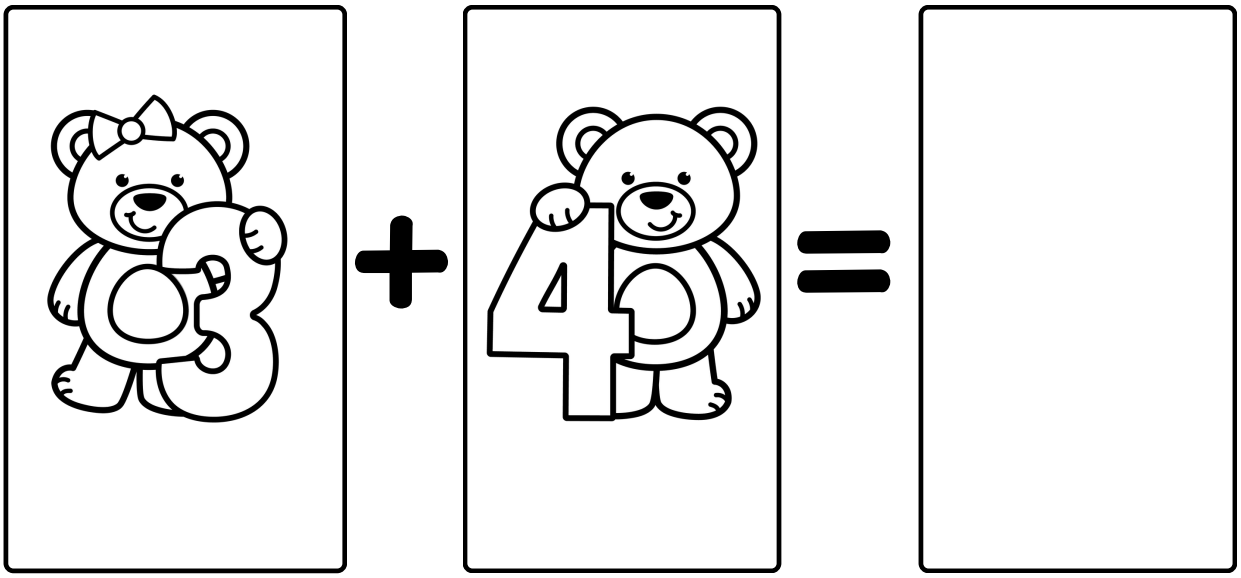

Directions: Count the numbers the bears are holding together to find the total.
Cut and paste the bear who is holding the total.

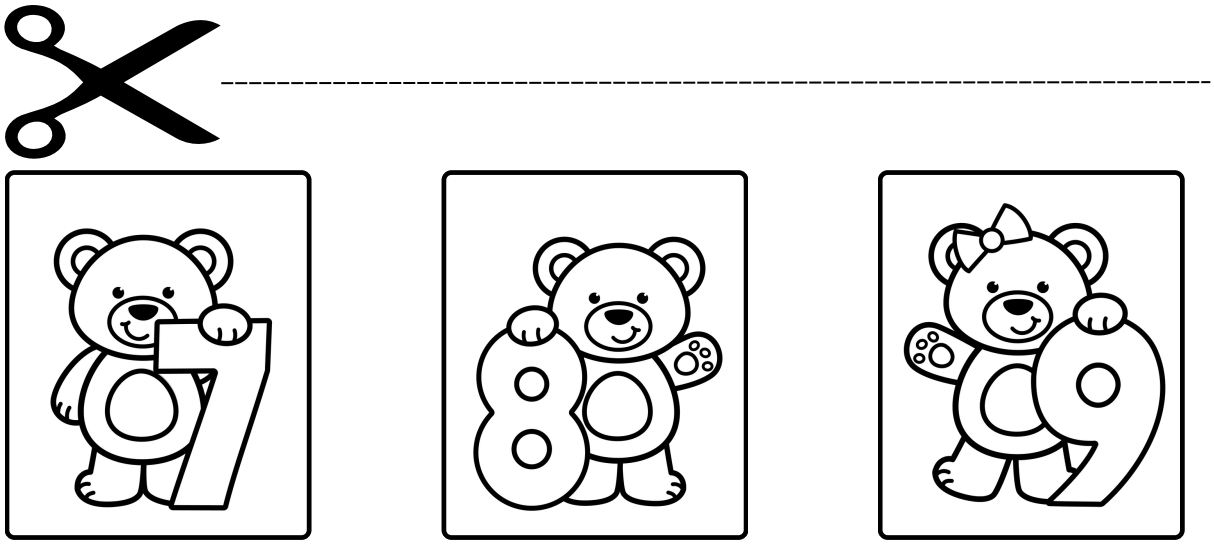

© Learn Grow Aspire By Anna K

Name: _____

TEDDY BEAR ADDITION

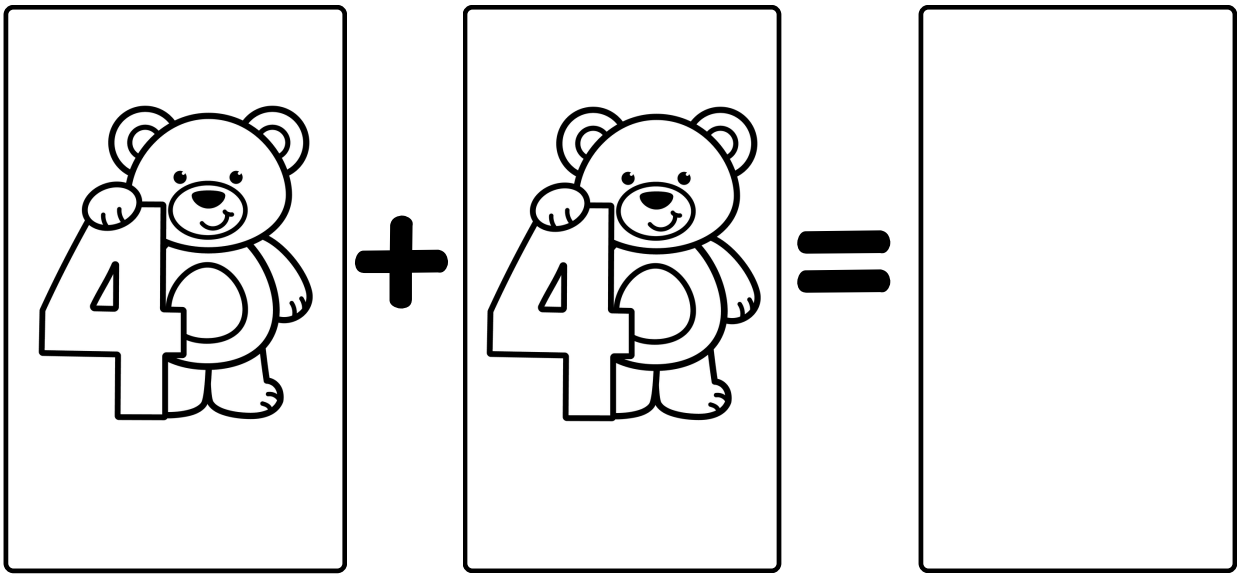

Directions: Count the numbers the bears are holding together to find the total.
Cut and paste the bear who is holding the total.

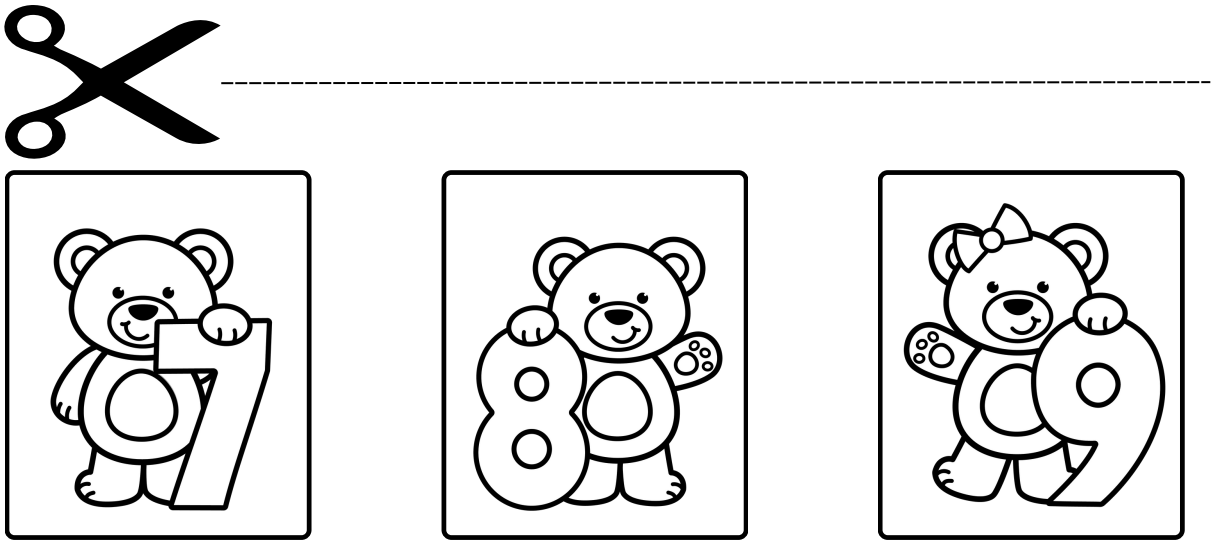

© Learn Grow Aspire By Anna K

Name: _____

TEDDY BEAR ADDITION

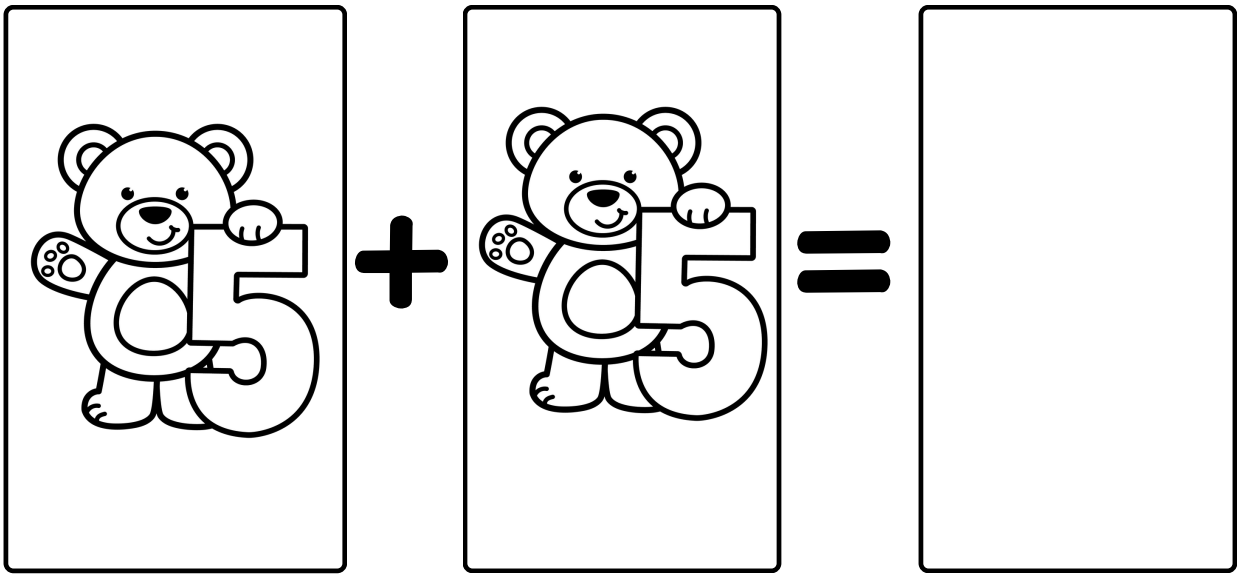

Directions: Count the numbers the bears are holding together to find the total.
Cut and paste the bear who is holding the total.

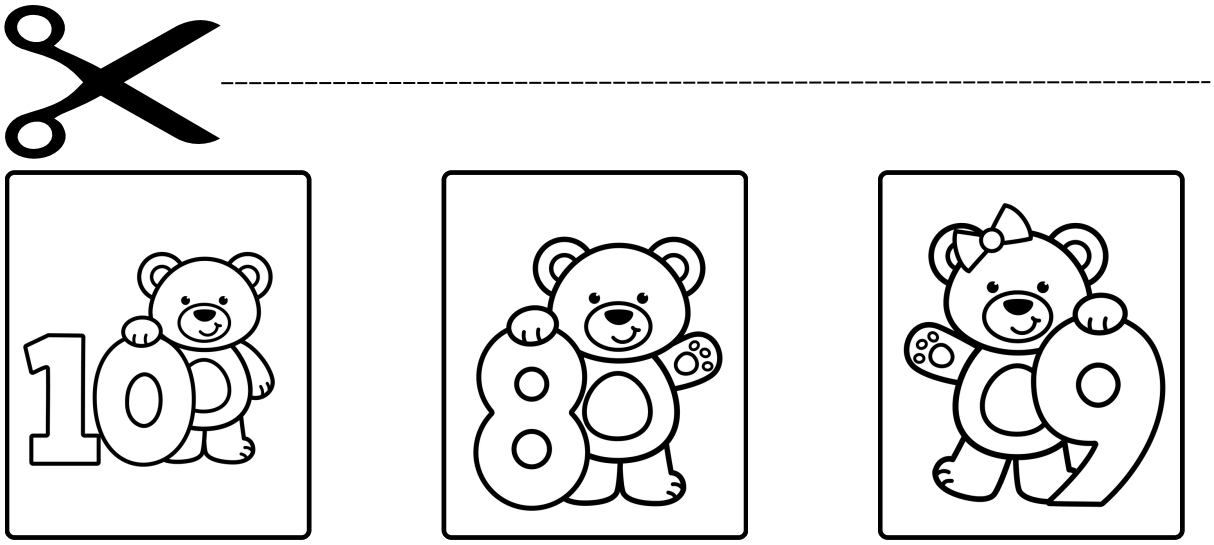

© Learn Grow Aspire By Anna K